1.

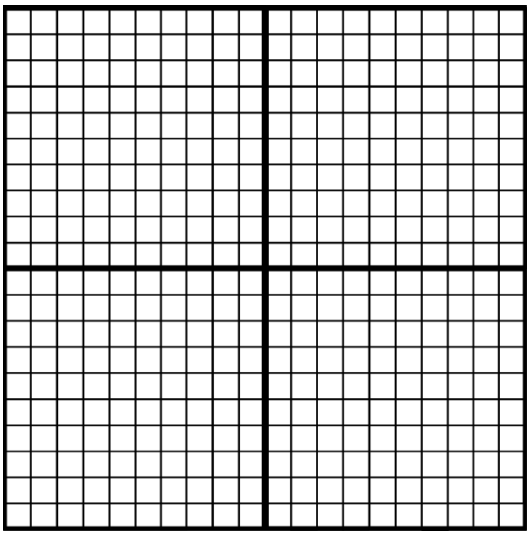

$x - 3y = 6$

2.

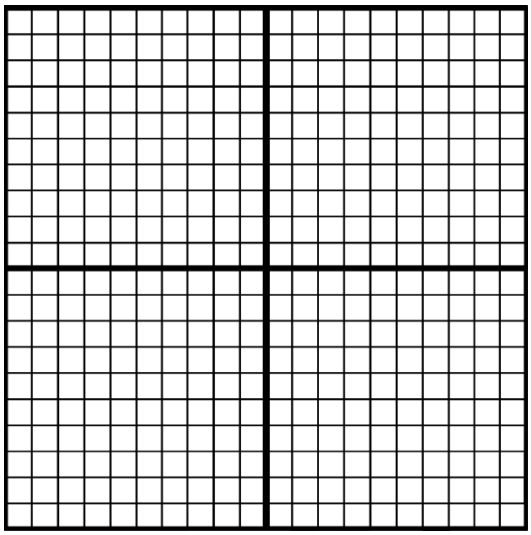

$2x + 3y = -6$

3.

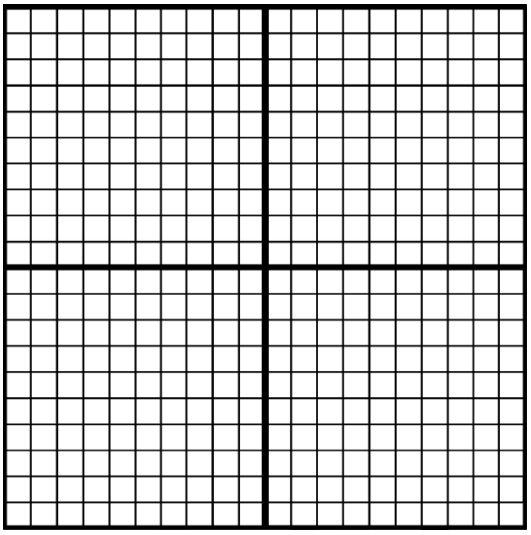

$2x - y = -3$

4.

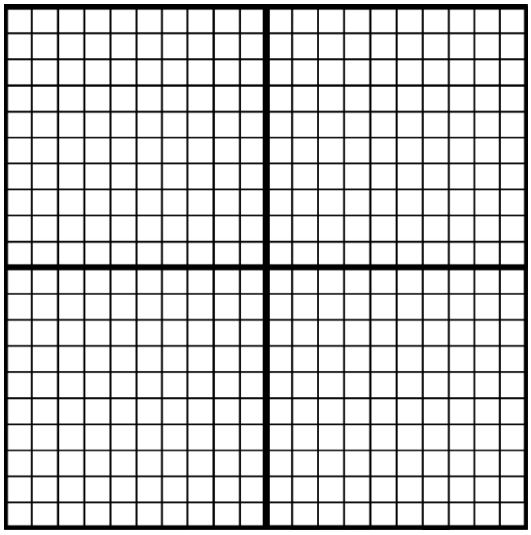

$x - y = 4$

5.

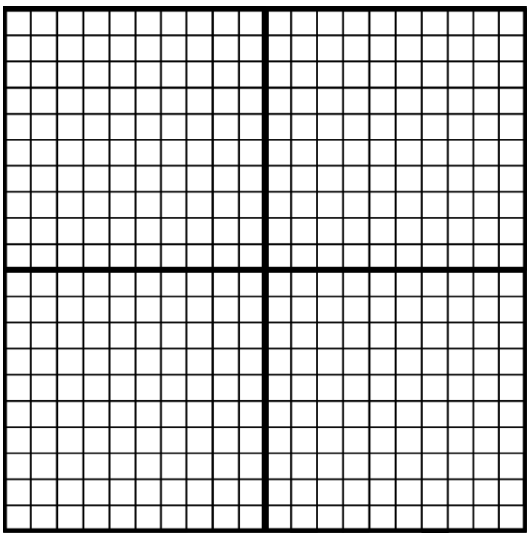

$x + 5y = 5$

6.

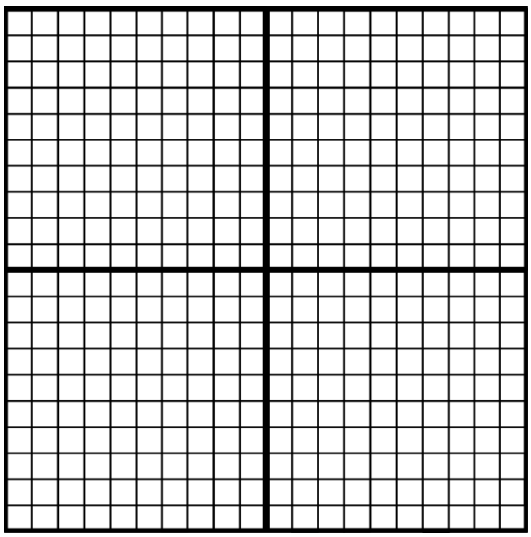

$3c - 4y = 28$